A HANDS ON COUNTING BOOK **(STARTER EDITION)**

COUNT AND COLOR!!

WITH SUPER FUN ACTIVITIES FOR AGES **3+**

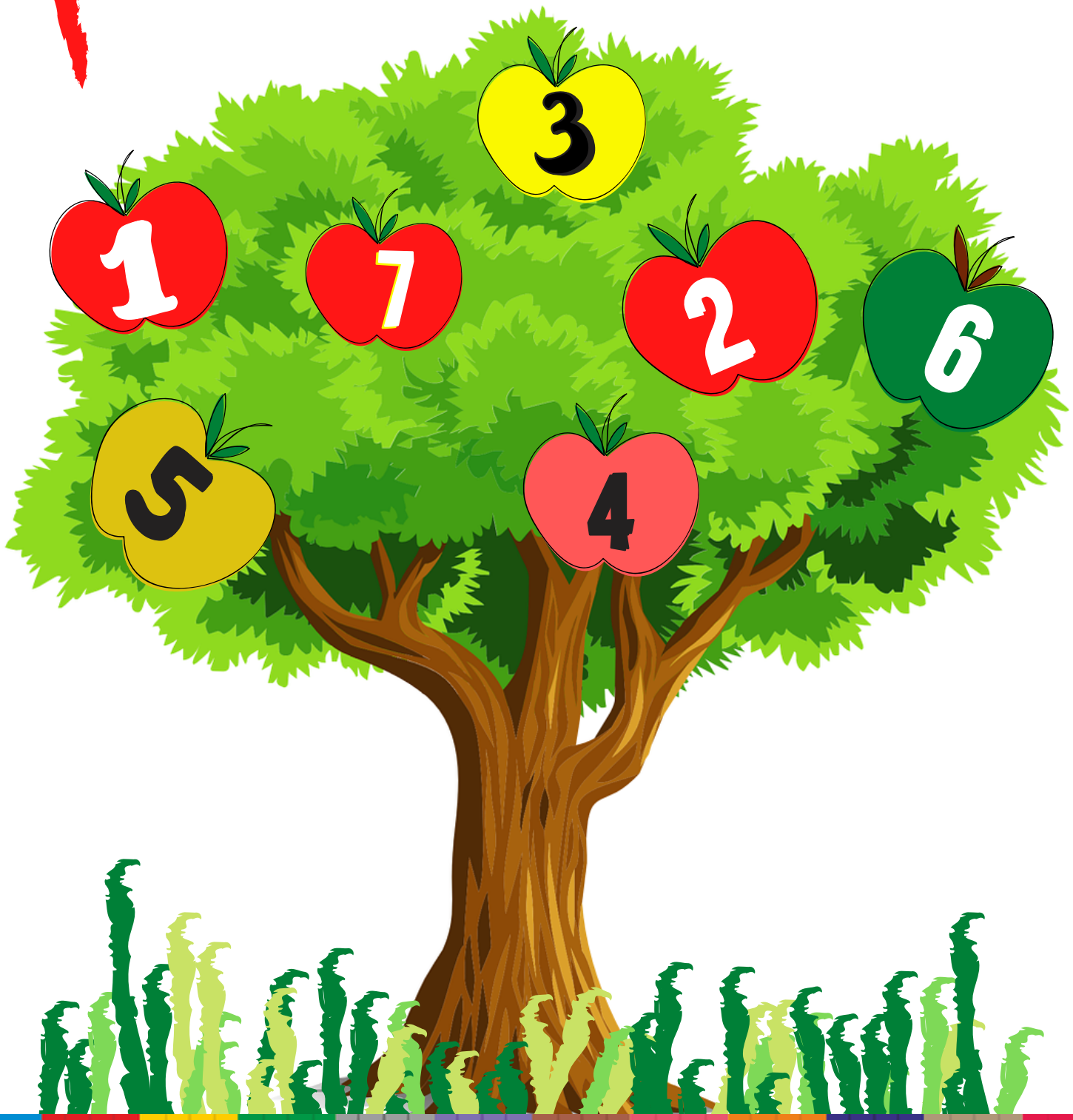

COUNTING CHART

PRACTICE BY COUNTING THE APPLES

1. 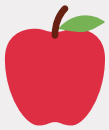
2. 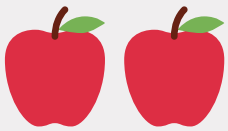
3. 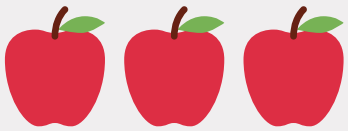
4. 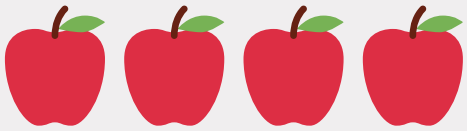
5. 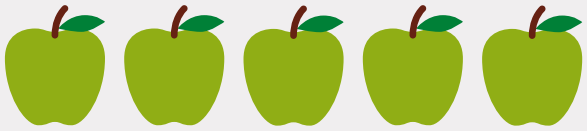
6. 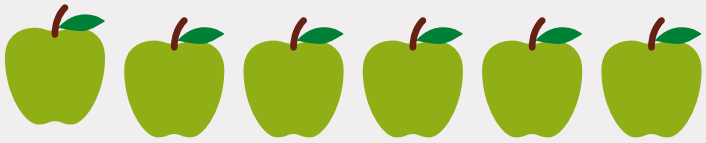
7. 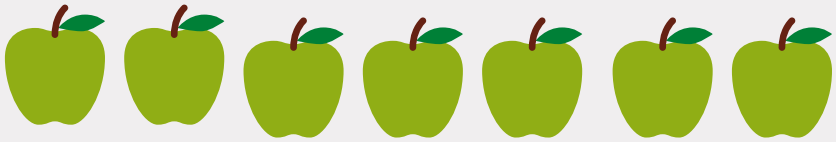
8. 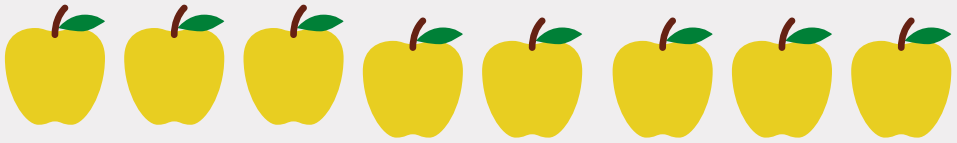
9. 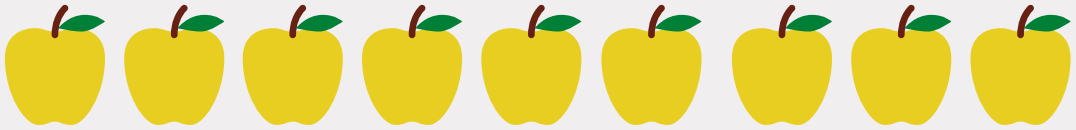
10. 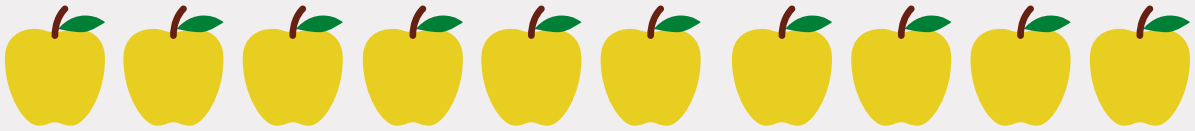

COUNTING PRACTICE

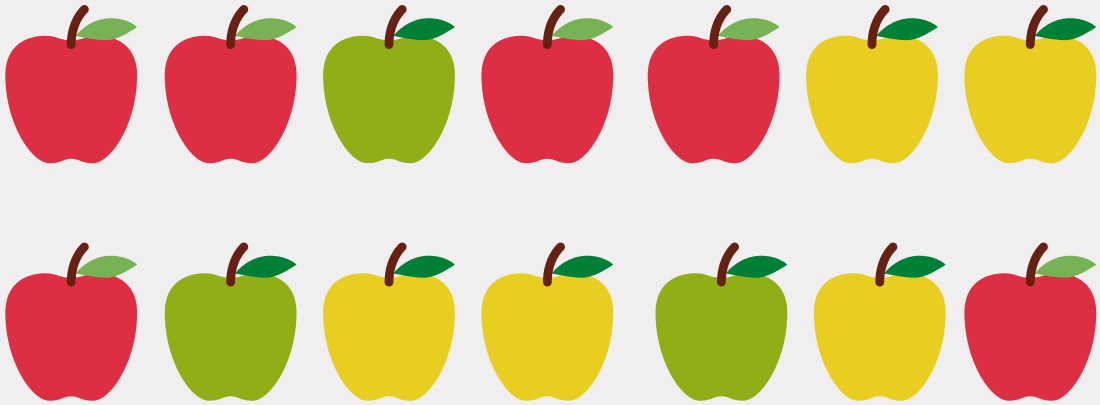

WRITE THE TOTAL NUMBER OF APPLES OF EACH COLOR

RED APPLES?? _____

GREEN APPLES?? _____

YELLOW APPLES?? _____

COUNT AND WRITE

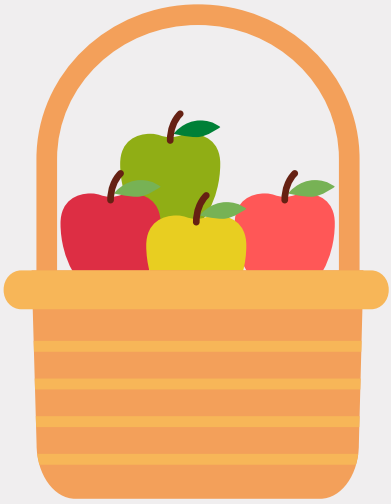

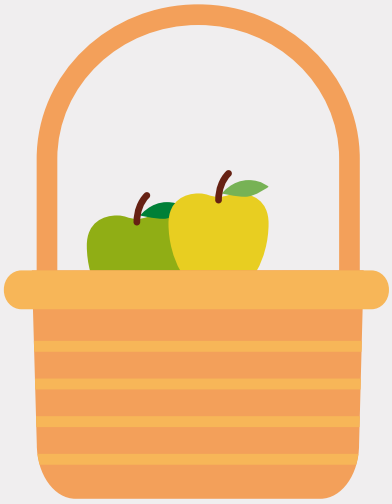

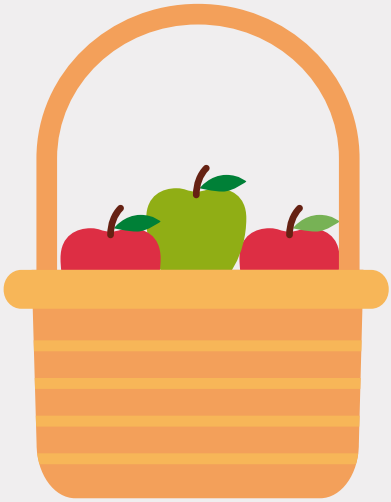

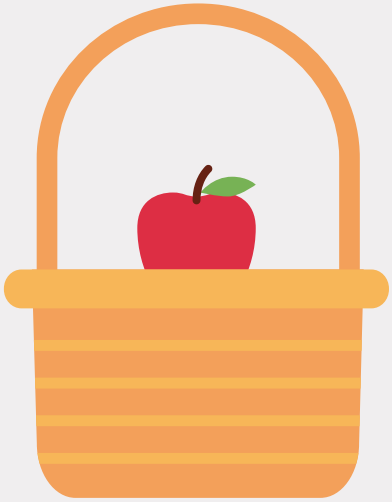

COUNT THE APPLES IN EACH BASKET AND WRITE

HOW MANY APPLES ARE THERE ALTOGETHER??

COUNT AND COLOR!

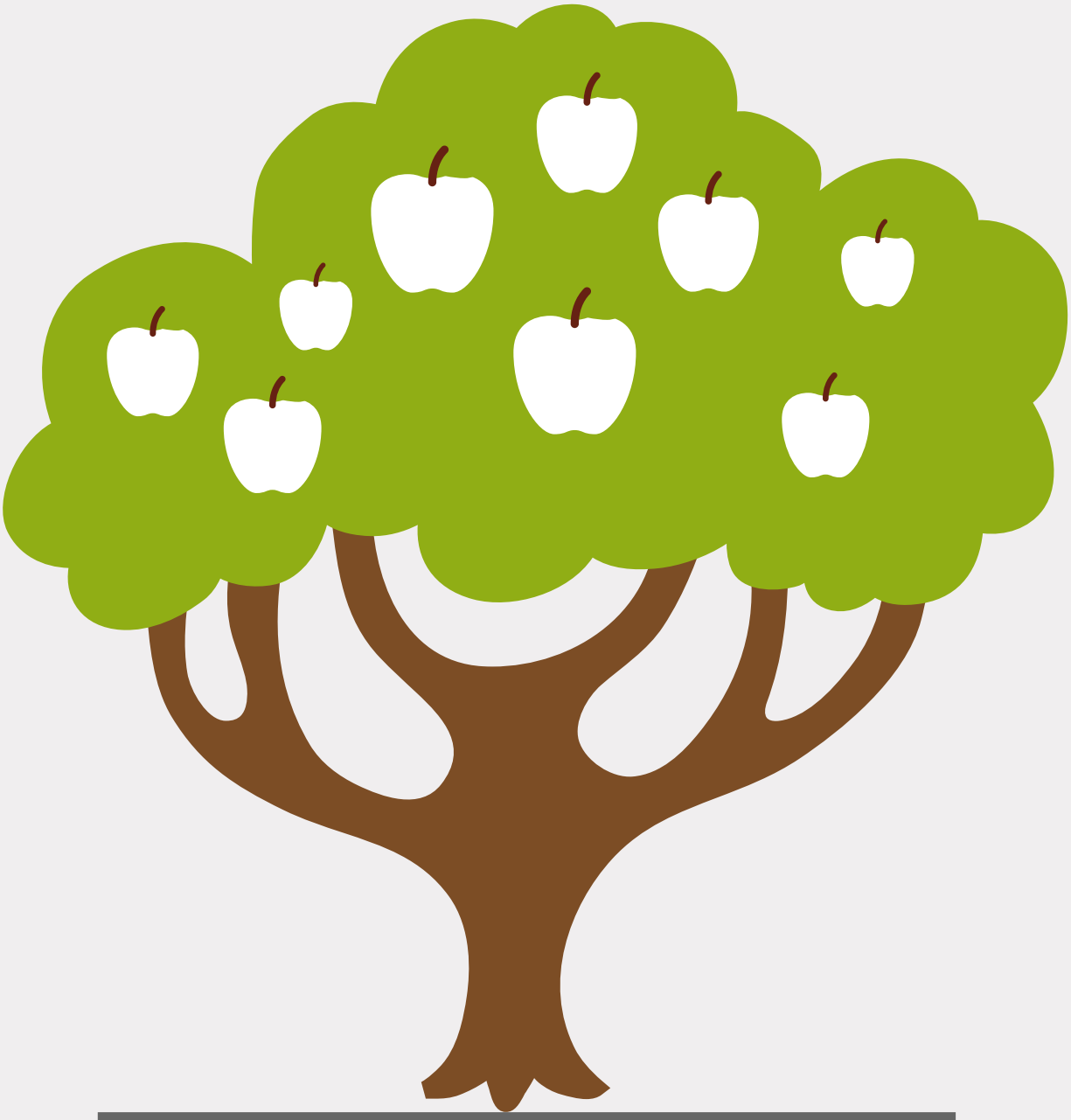

COUNT AND COLOR THE APPLES IN THE TREE

COLOR **1** APPLE **RED**

COLOR **3** APPLES **GREEN**

COLOR **5** APPLES **YELLOW**

TOTAL APPLES:

COUNT AND COLOR!

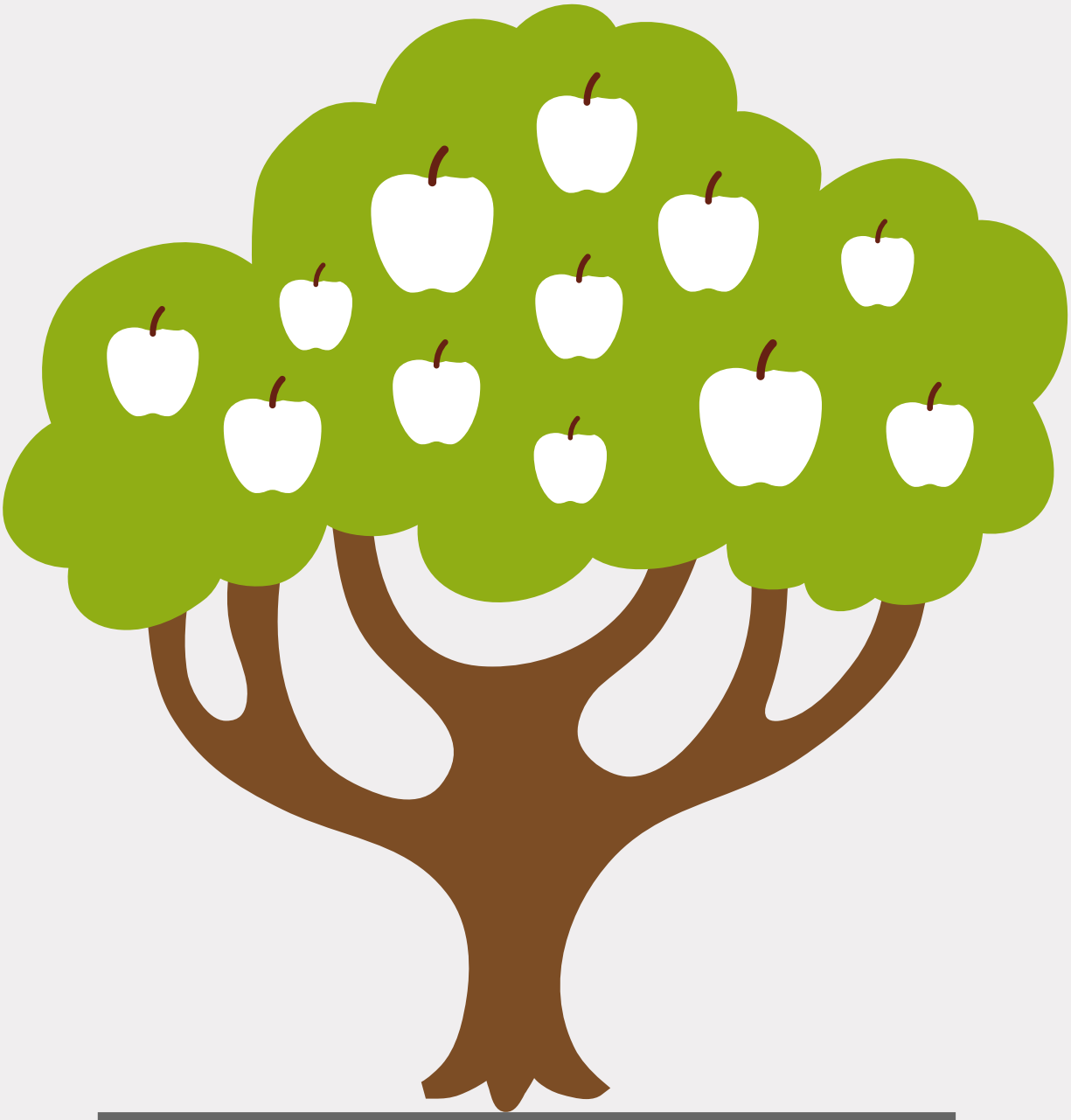

COUNT AND COLOR THE APPLES IN THE TREE

COLOR **6** APPLES **RED**

COLOR **4** APPLES **GREEN**

COLOR **2** APPLES **YELLOW**

TOTAL APPLES:

COUNT AND COLOR!

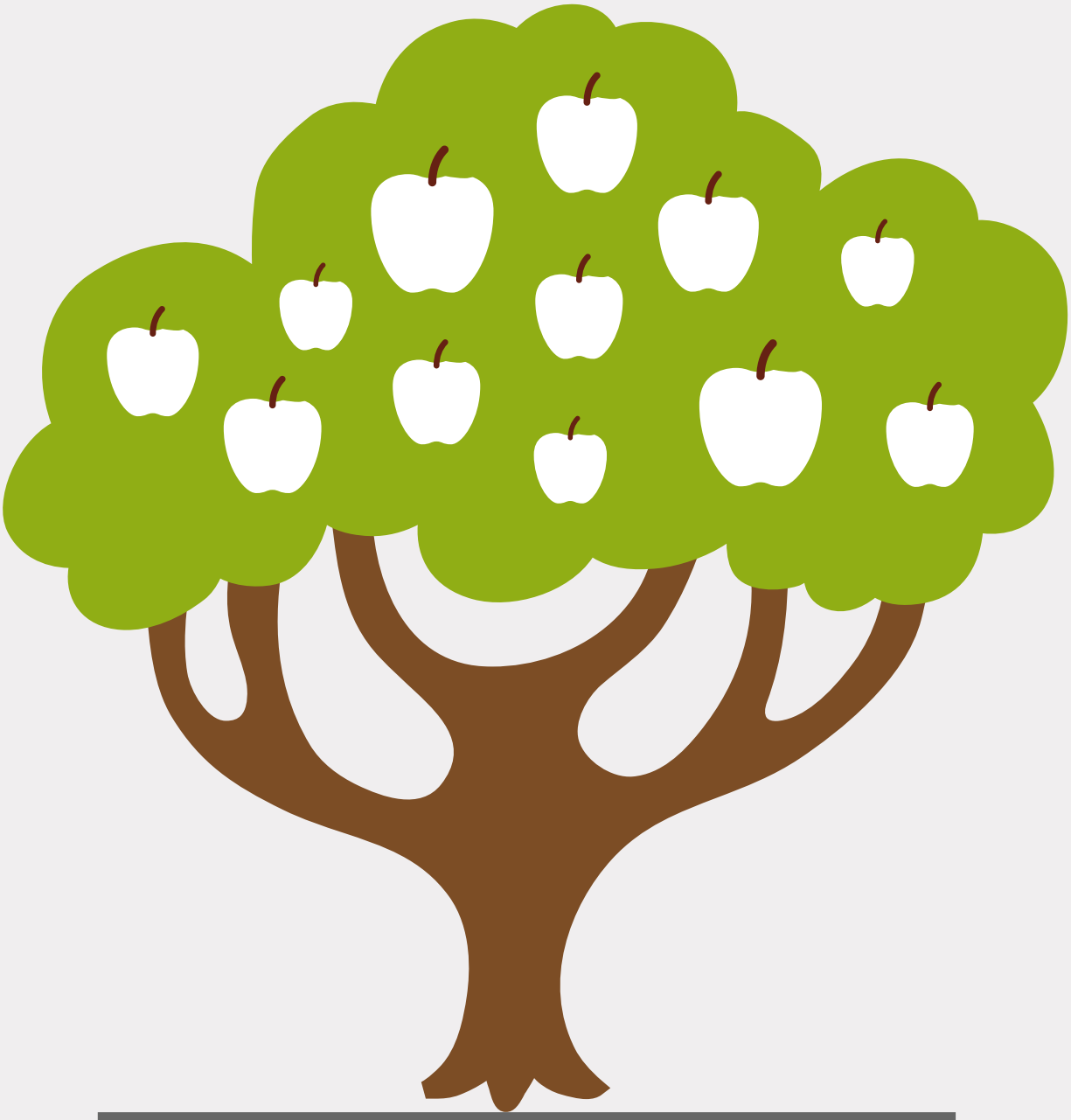

COUNT AND COLOR THE APPLES IN THE TREE

COLOR **7** APPLES **RED**

COLOR **1** APPLES **GREEN**

COLOR **4** APPLES **YELLOW**

TOTAL APPLES:

COUNT AND COLOR!

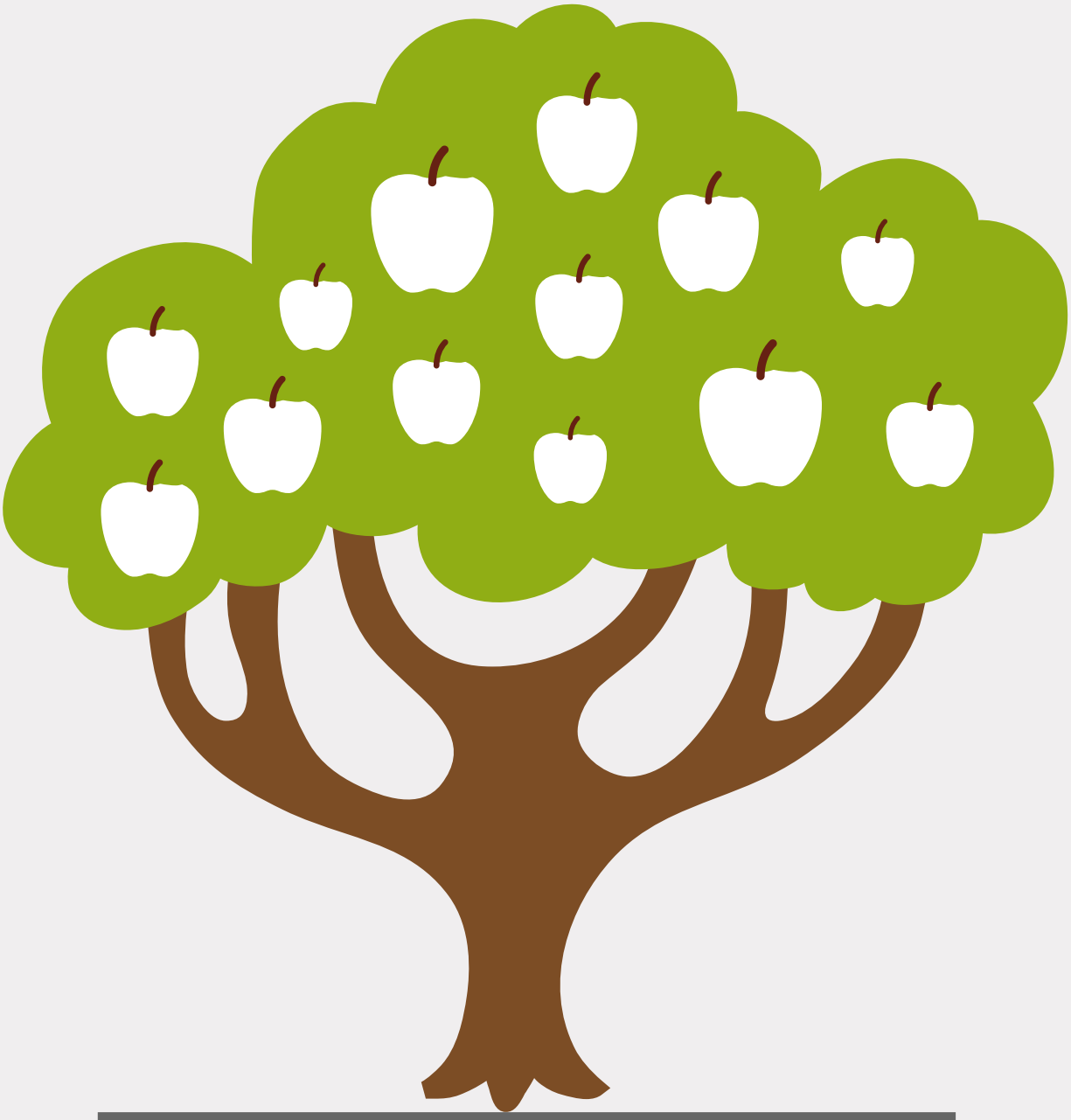

COUNT AND COLOR THE APPLES IN THE TREE

COLOR 10 APPLES RED

COLOR 1 APPLES GREEN

COLOR 3 APPLES YELLOW

TOTAL APPLES:

COUNT AND COLOR!

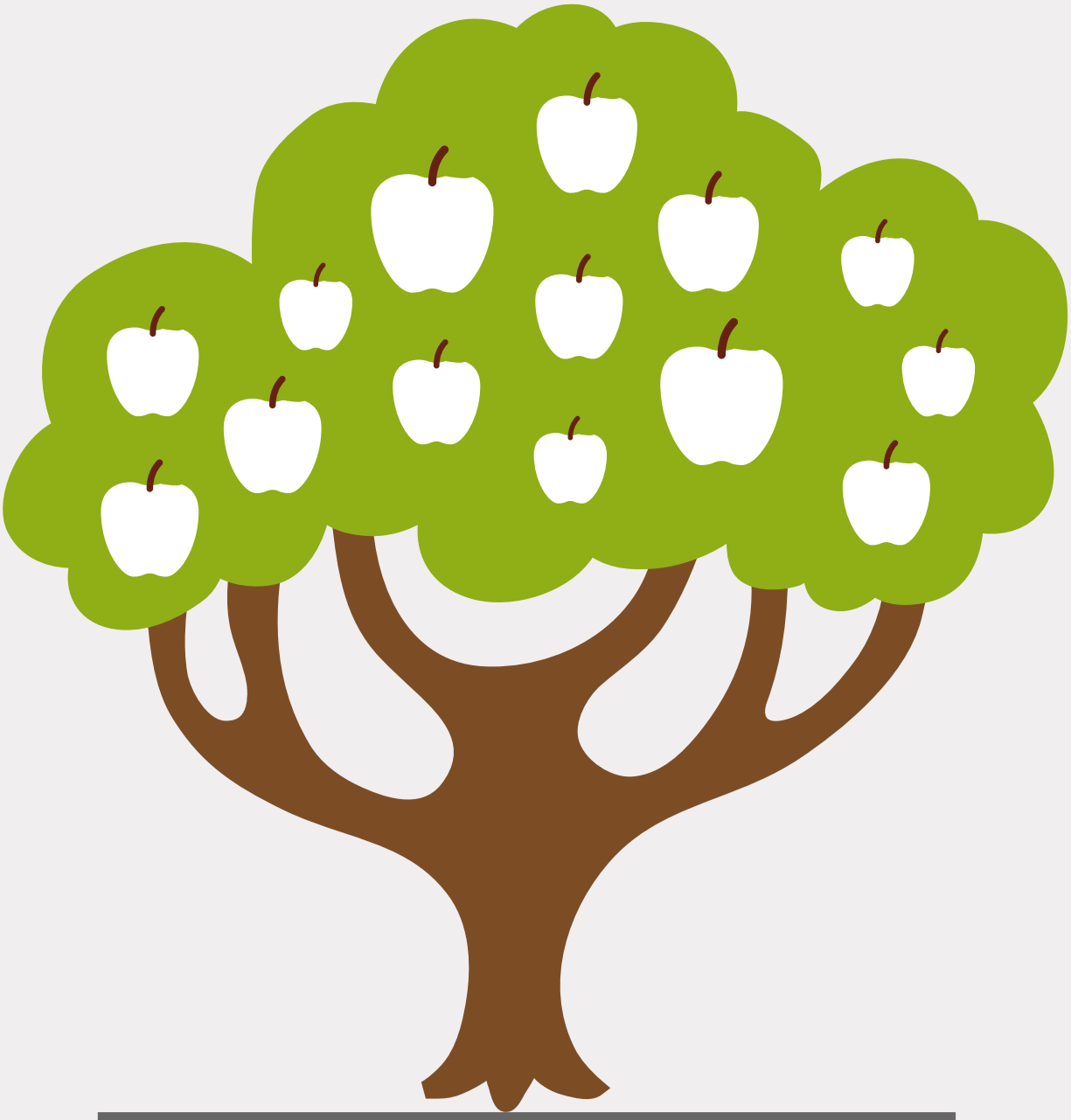

COUNT AND COLOR THE APPLES IN THE TREE

COLOR **5** APPLES **RED**

COLOR **9** APPLES **GREEN**

TOTAL APPLES: